Name_____

Date_____

Notes: Minerals

Silicate Minerals

The composition of the earth's crust can be found on P._____ of the ESRT.
According to the chart these are the two most common elements found in the crust:_____
Minerals that are at least in part composed of these elements are called_____
Examples of these minerals include:_____

The structure in minerals that are made from these elements is called _____

Formula:

_____

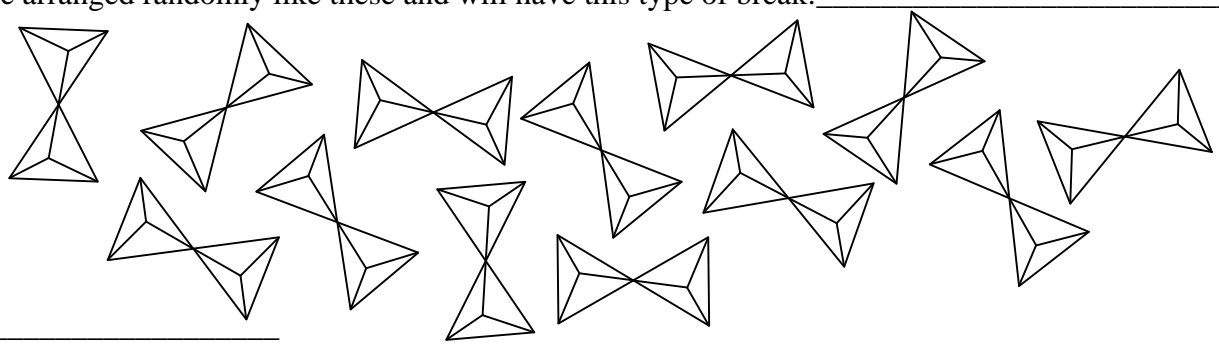

These may be arranged randomly like these and will have this type of break:_____

Example:_____

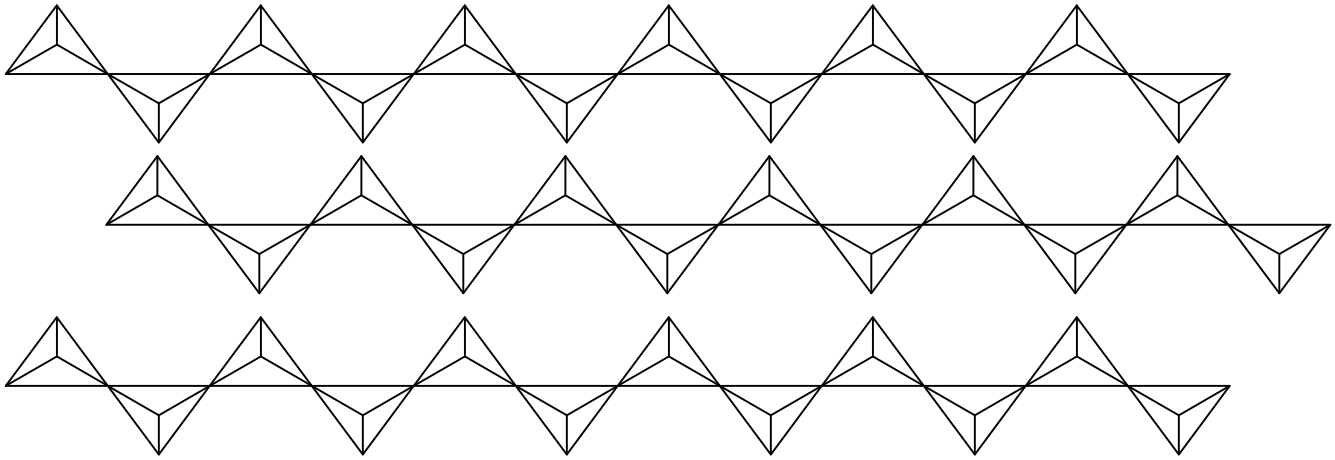

They may be arranged in chains like this and will have this type of break:_____

Example:_____